مدارس العناية – ثنائية اللغة
Al-Enayah Bilingual School
مستقبل أبنائك يبدأ بلغتين

Second Semester of the Academic Year 1447-2025

Worksheet (12)

Level	2	Name	
Subject	Science	Class	

First: Circle the correct answer for each of the following.

1	Which star is the closest star to our planet Earth?				
A	The moon 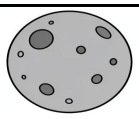	B	The Sun 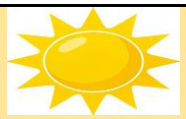	C	Mars
2	Why does the Moon appear to change its shape throughout the month? 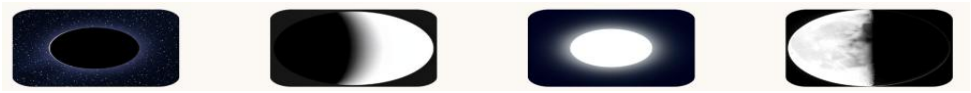				
A	It is growing	B	The clouds cover it	C	Because of the Moon phases

Second: Read the sentences. Write (T) if it is True. Write (F) if it is False.

Sentence	True (T) or False (F)
1. The Moon makes its own light, just like a flashlight. 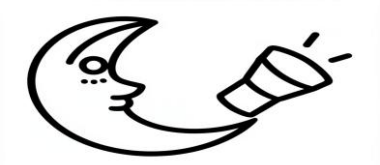	F
2. The Moon is made of rock. 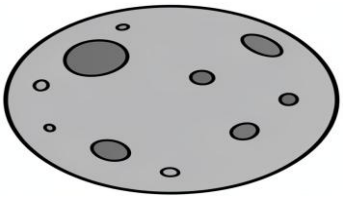	T
3. Stars are made of hot, glowing gases. 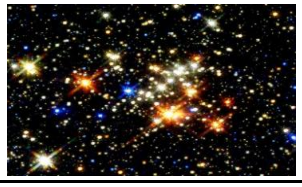	T
4. All stars are the same color.	F